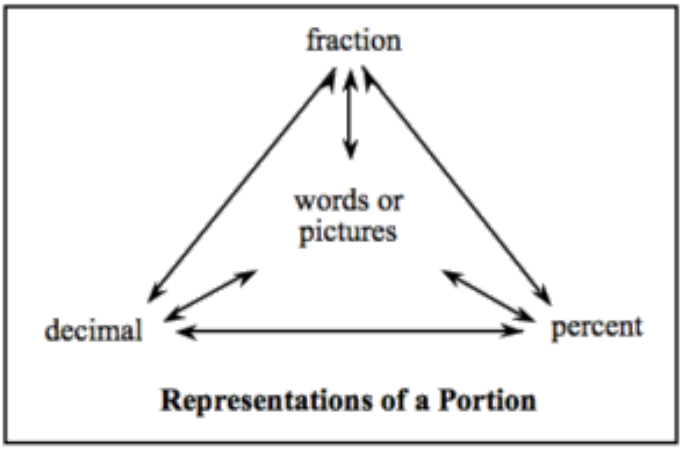

Complete the web if the center is "five-sixths".

Complete the web to fit the situation represented by this quote from an article:

"Youth exposure to alcohol advertising on U.S. television increased 71%..."

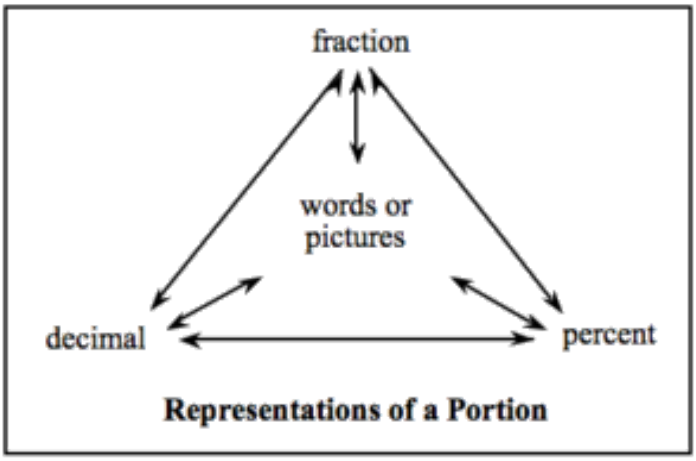

Complete the web to fit the situation represented by the diagram below.

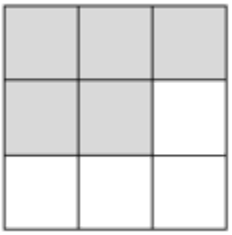

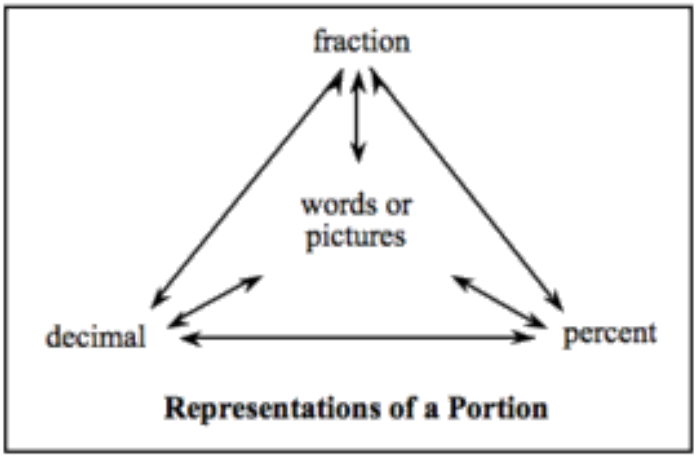

Complete the web if the center is "$\frac{4}{12}$".

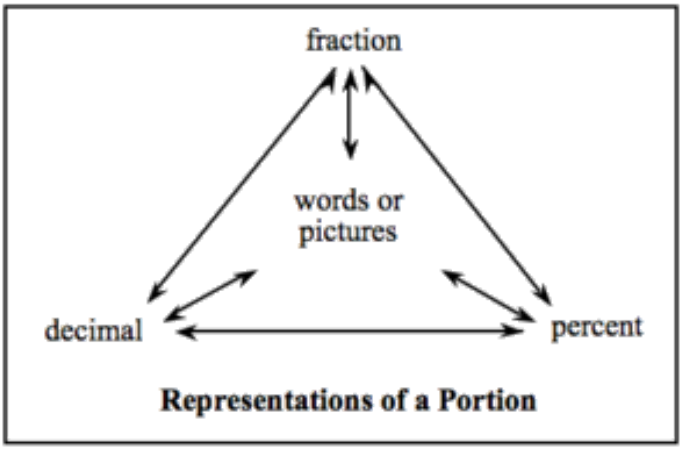

Complete the web to fit the situation represented by this quote from an article:

"Youth exposure to social media is 93%"

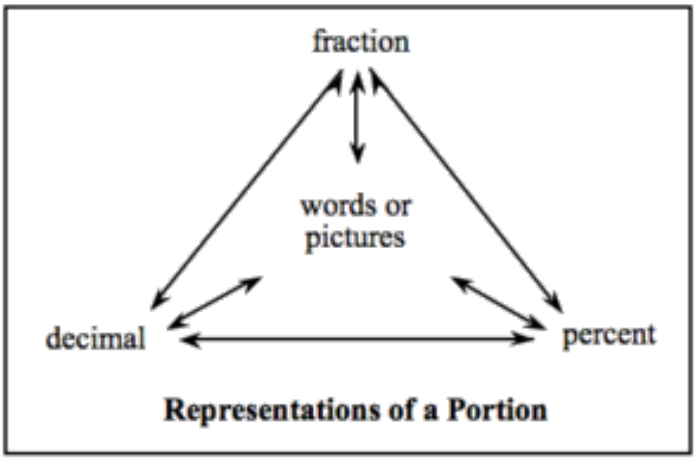

Complete the web to fit the situation represented by the diagram below.

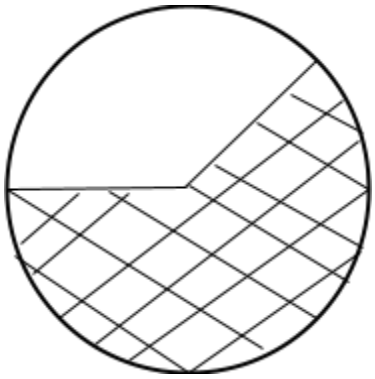

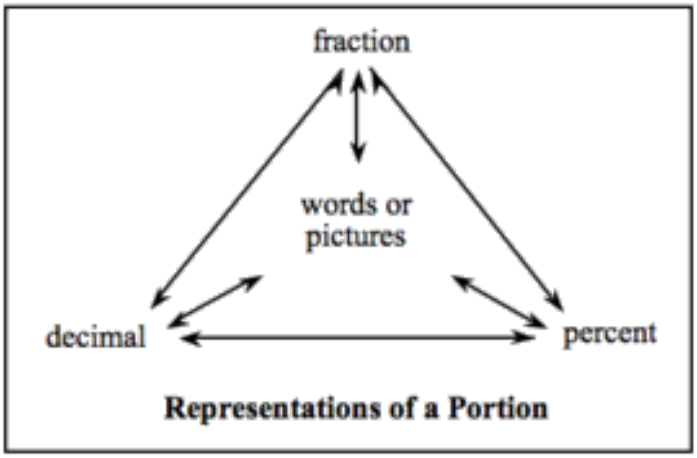